Numicon Shapes Number Bonds of 5 Missing Numbers

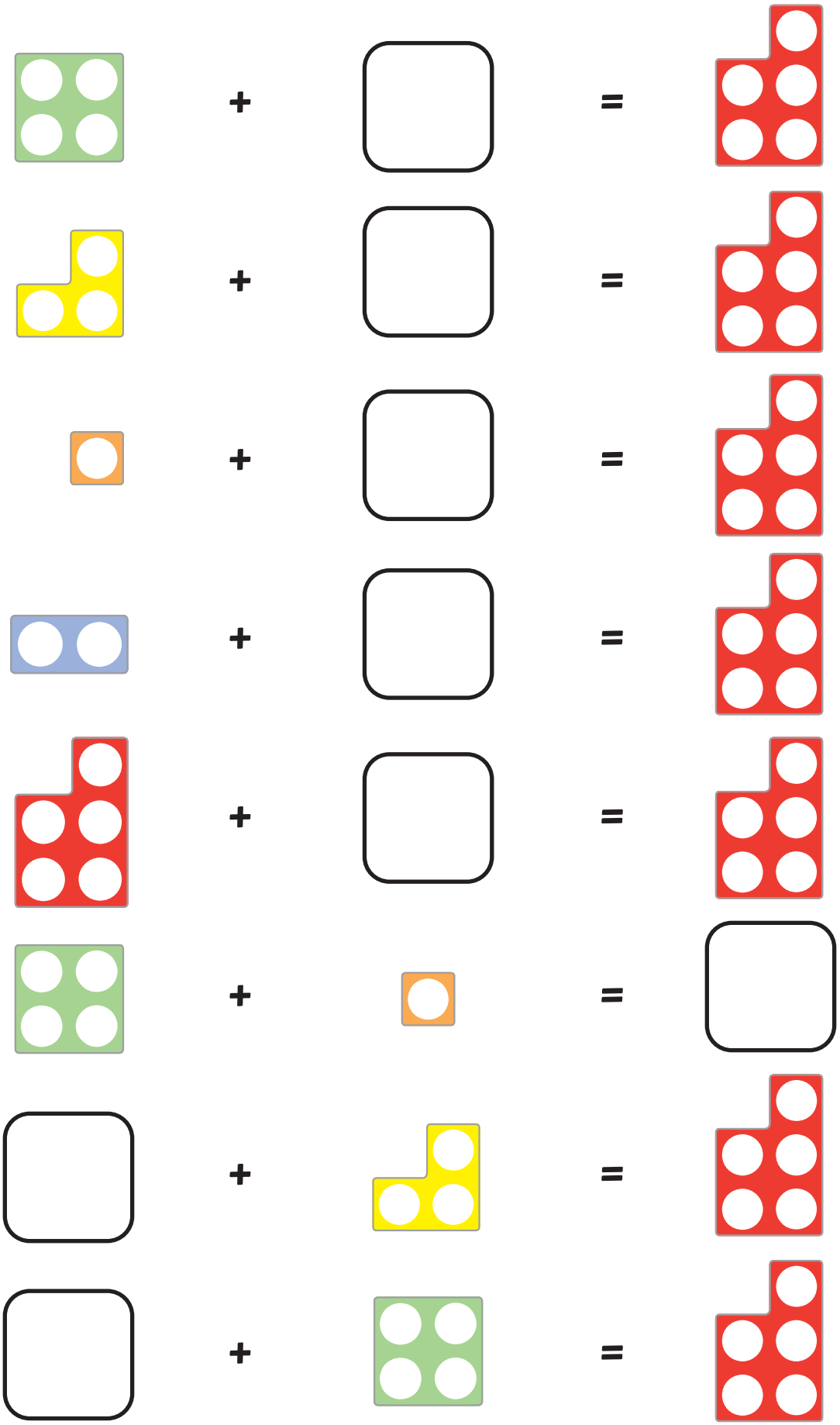

Use the Numicon Shapes to work out and write the missing number in each box.

REGENT STUDIES
Focused education on life's walk!
www.regentstudies.com